Name: _____

# Quest for the Quadrilateral

Look at each of the following groups of shapes. Circle the letter of the shape that is a quadrilateral.

1.

A 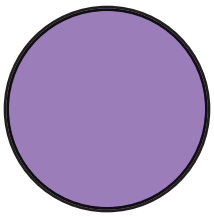

B 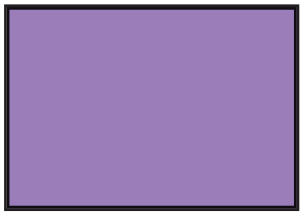

C 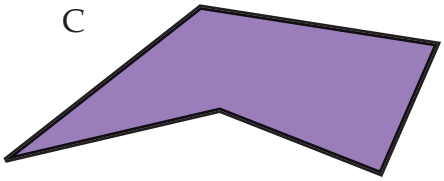

2.

A 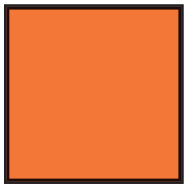

B 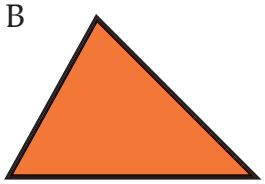

C 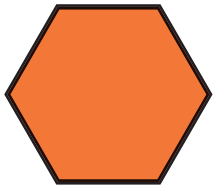

3.

A 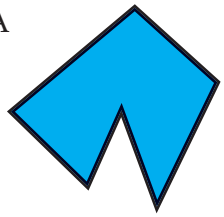

B 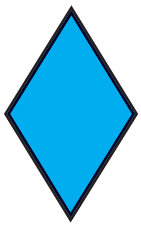

C 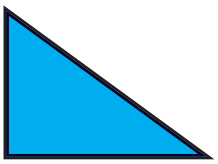

4.

A 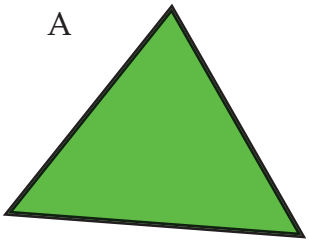

B 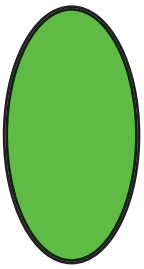

C 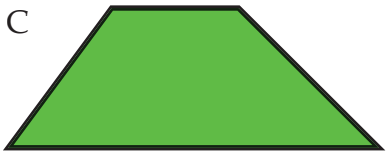

Copyright © 2012 k12mathworksheets.com. All Rights Reserved. Free for educational use at home or in classrooms.

Name: _____

# Quest for the Quadrilateral

Look at each of the following groups of shapes. Circle the letter of the shape that is a quadrilateral.

1.

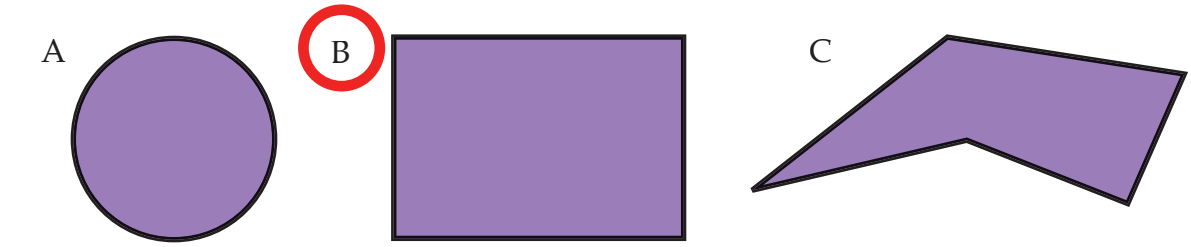


2.

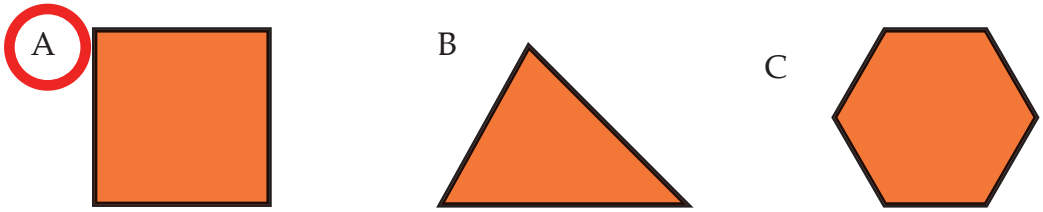


3.

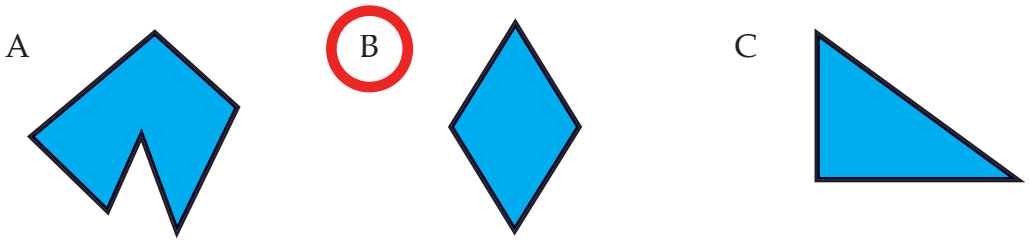


4.

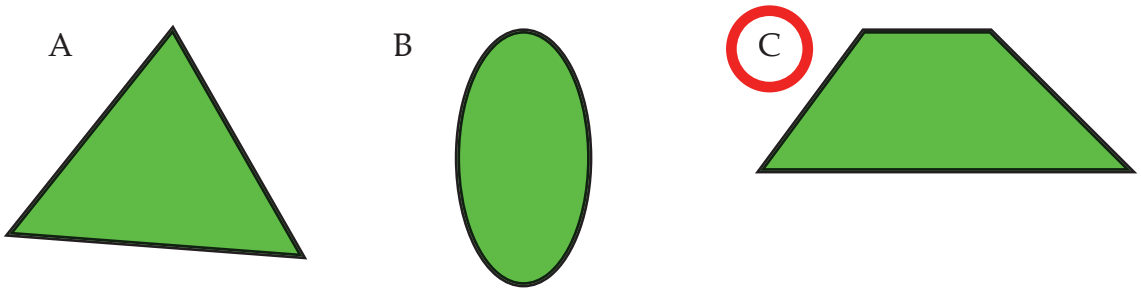


Copyright © 2012 k12mathworksheets.com. All Rights Reserved. Free for educational use at home or in classrooms.