Name: _____

Draw the Line of Symmetry

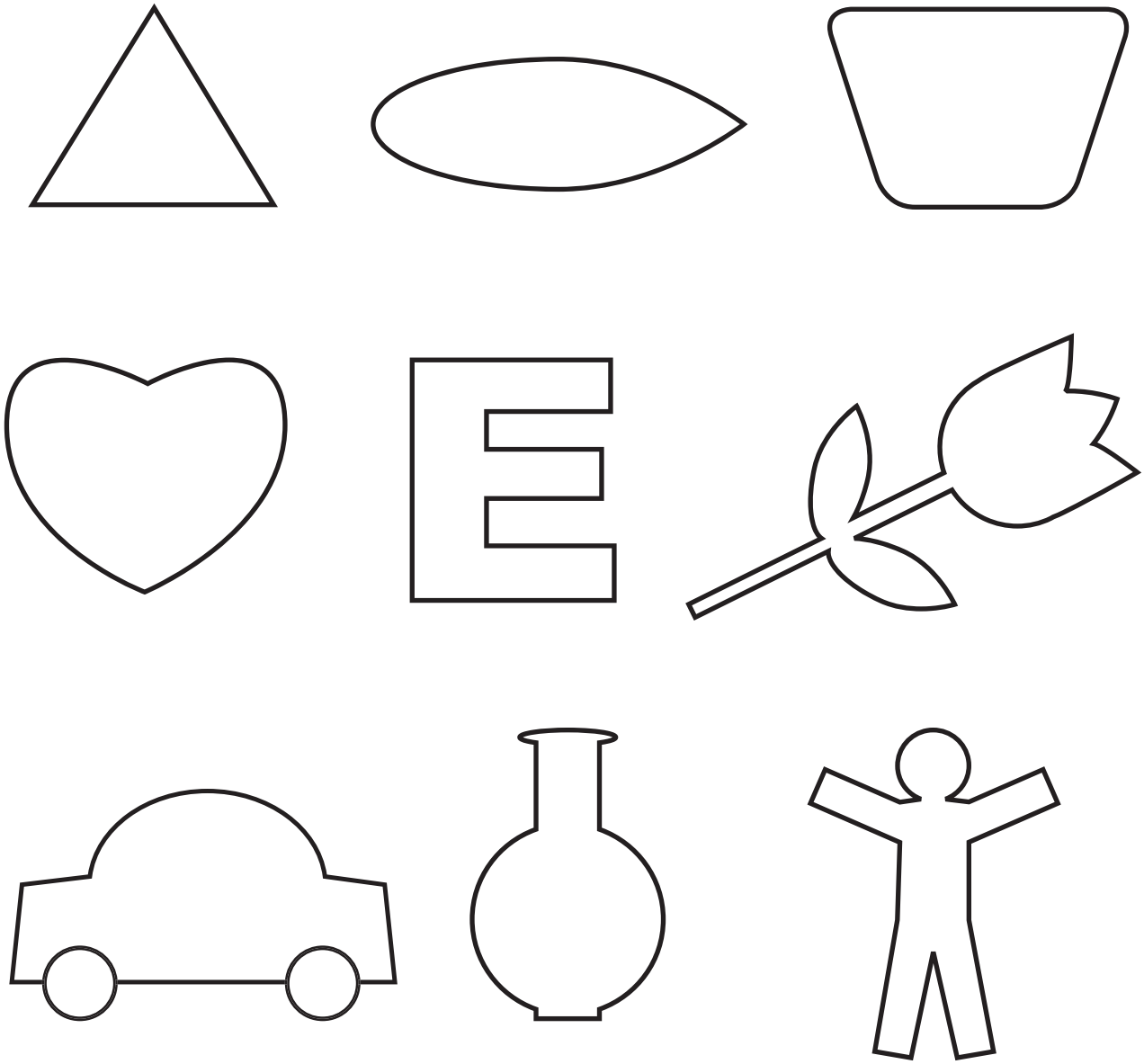

Draw the line of symmetry in each of the folowing shapes

Copyright © 2012 k12mathworksheets.com. All Rights Reserved. Free for educational use at home or in classrooms.

Name: _____

Draw the Line of Symmetry

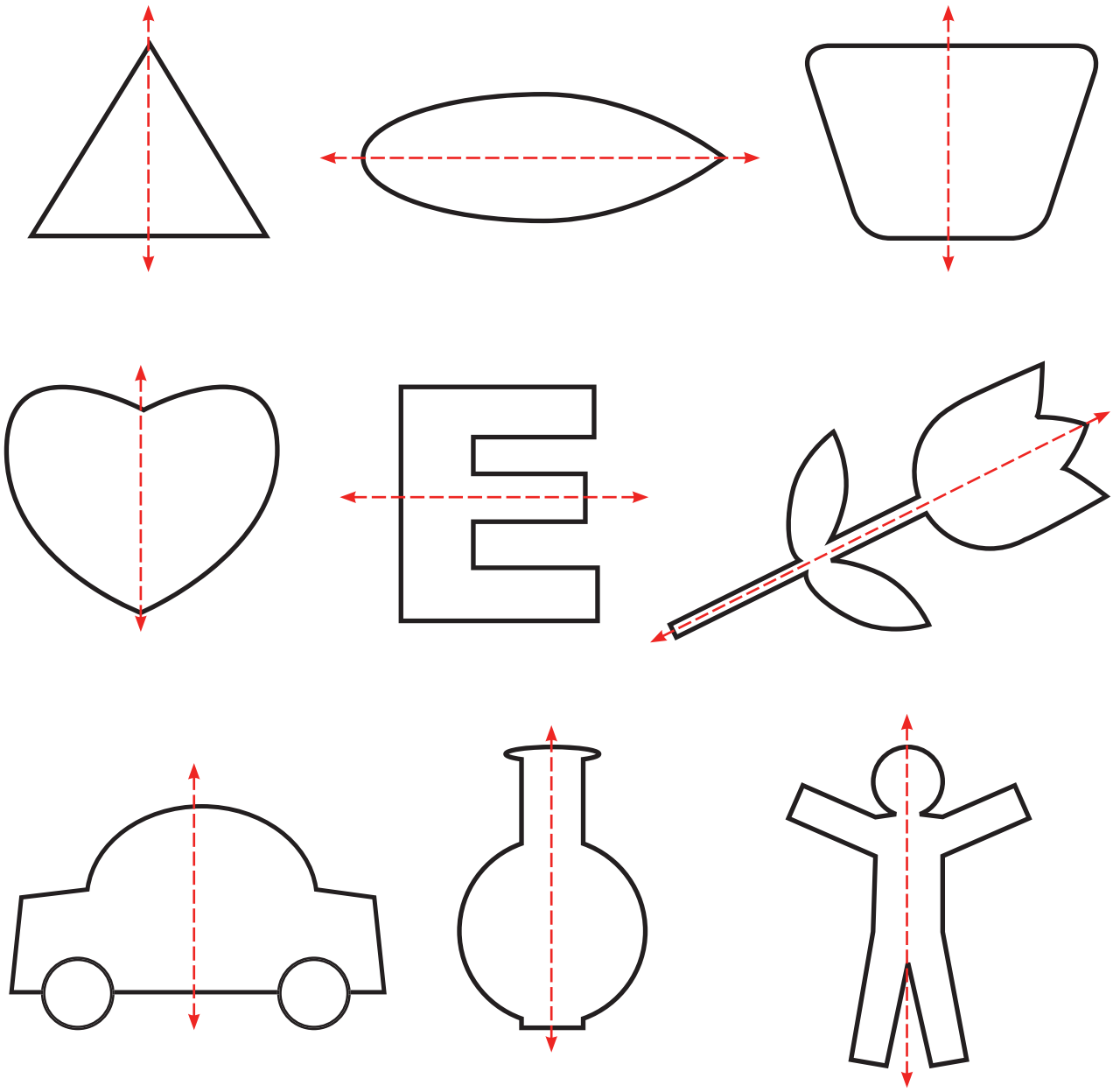

Draw the line of symmetry in each of the folowing shapes

Copyright © 2012 k12mathworksheets.com. All Rights Reserved. Free for educational use at home or in classrooms.