Name: _____

Shapes: Divide in Half

Draw a line through each of the following shapes to make 2 equal parts.

A

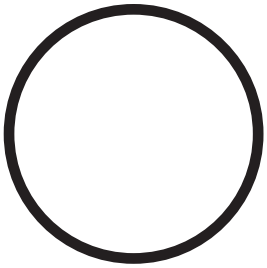

B

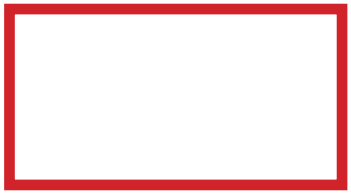

C

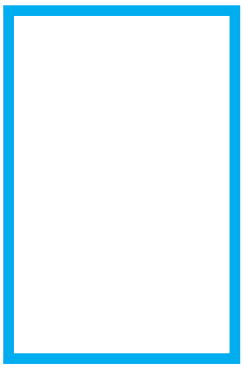

D

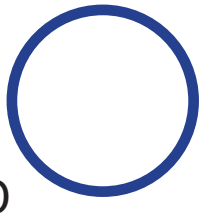

E

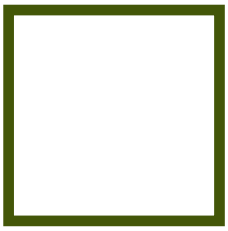

F

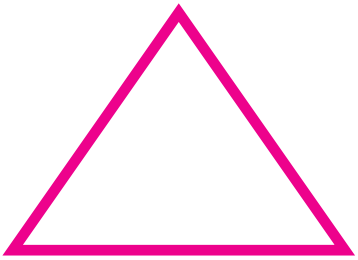

G

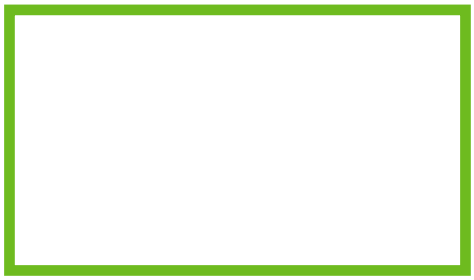

Copyright © 2013 k12mathworksheets.com. All Rights Reserved. Free for educational use at home or in classrooms.

Name: Key

Shapes: Divide in Half

Draw a line through each of the following shapes to make 2 equal parts.

Answers may vary. Examples of correct answers.

A

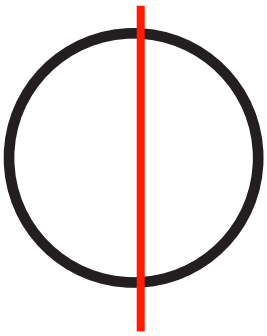

B

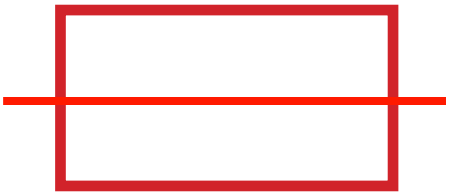

C

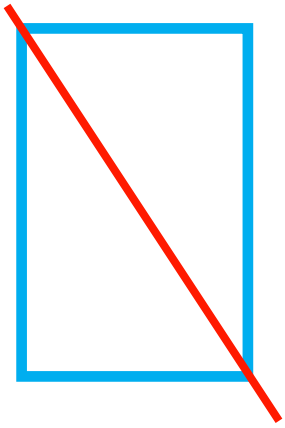

D

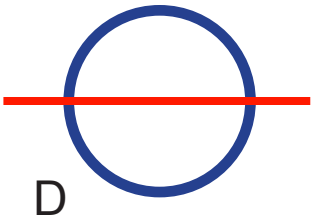

E

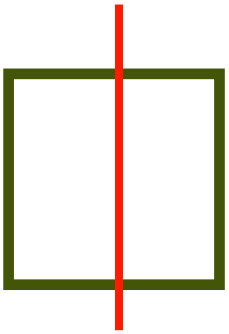

F

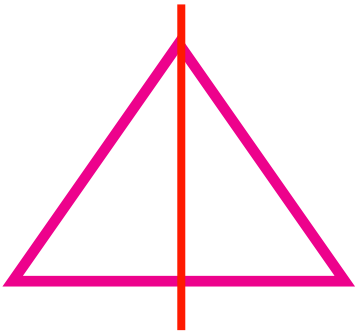

G

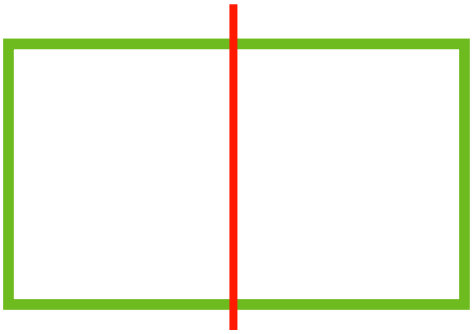

Copyright © 2013 k12mathworksheets.com. All Rights Reserved. Free for educational use at home or in classrooms.