Name: _____

# Working With Congruent Angles

**Part 1: Circle the congruent angle for each angle below.**

1) 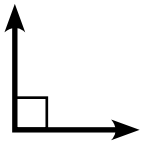

A) 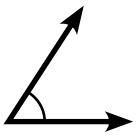

B) 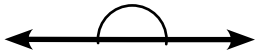

C) 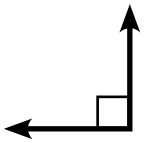

2) 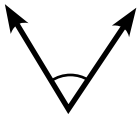

A) 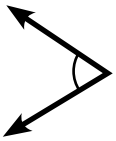

B) 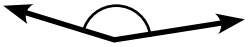

C) 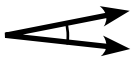

3) 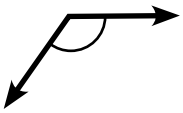

A) 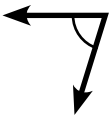

B) 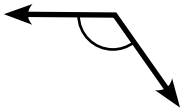

C) 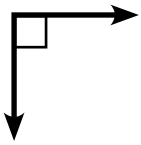

4) 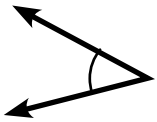

A) 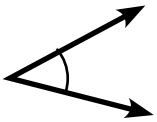

B) 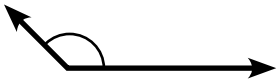

C) 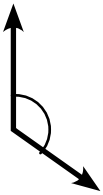

**Part 2: Draw a congruent angle for each angle below.**

A) 60º

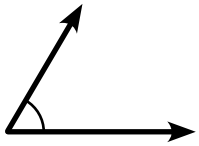

B) 120º

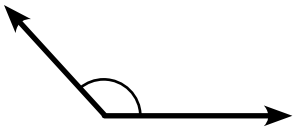

C) 30º

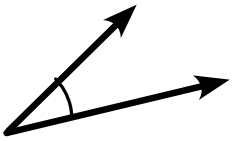

D) 200º

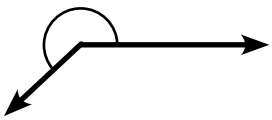

Copyright © 2014 k12mathworksheets.com. All Rights Reserved. Free for educational use at home or in classrooms.

Name: Key

# Working With Congruent Angles

**Part 1: Circle the congruent angle for each angle below.**

1) 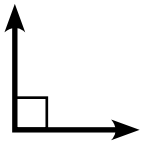

A) 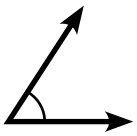

B) 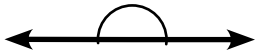

C) 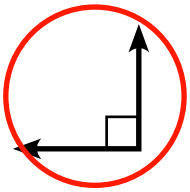

2) 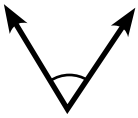

A) 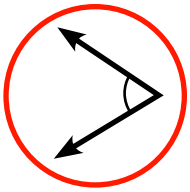

B) 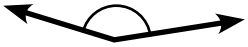

C) 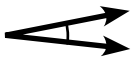

3) 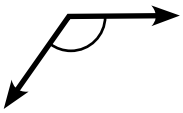

A) 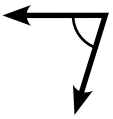

B) 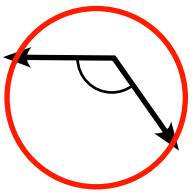

C) 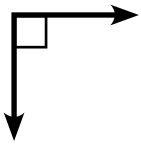

4) 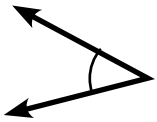

A) 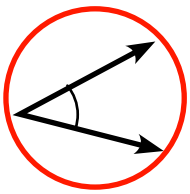

B) 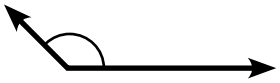

C) 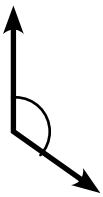

**Part 2: Draw a congruent angle for each angle below.**

Actual student answers will vary. Examples of correct answers:

A) 60º

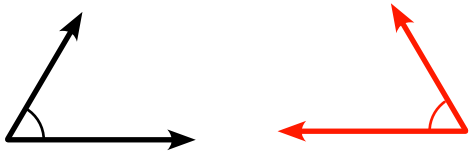

B) 120º

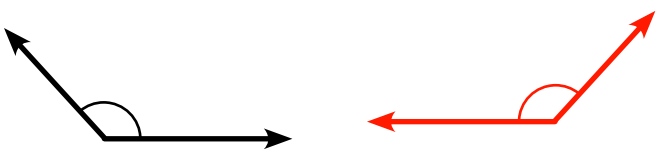

C) 30º

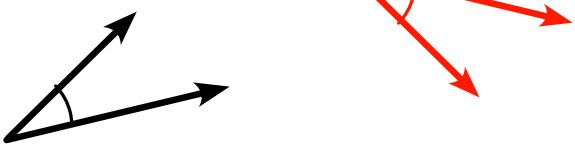

D) 200º

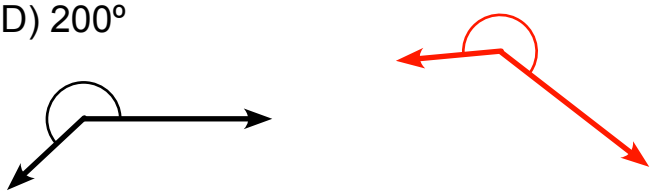

Copyright © 2014 k12mathworksheets.com. All Rights Reserved. Free for educational use at home or in classrooms.