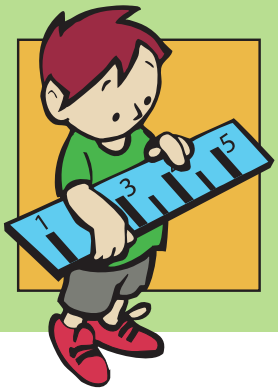

Name: _____

Measuring With a Ruler: Metric Units

There is a ruler below that you may cut out. Use it to measure the following objects. Write your answers in the blanks.

1.

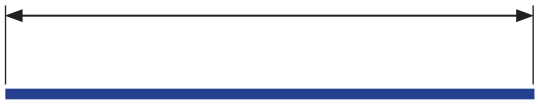

Length: _____

2.

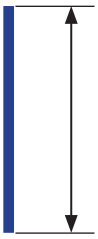

Height: _____

3.

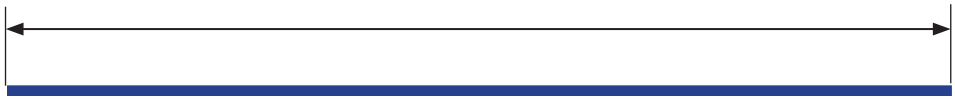

Length: _____

4.

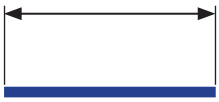

Length: _____

5.

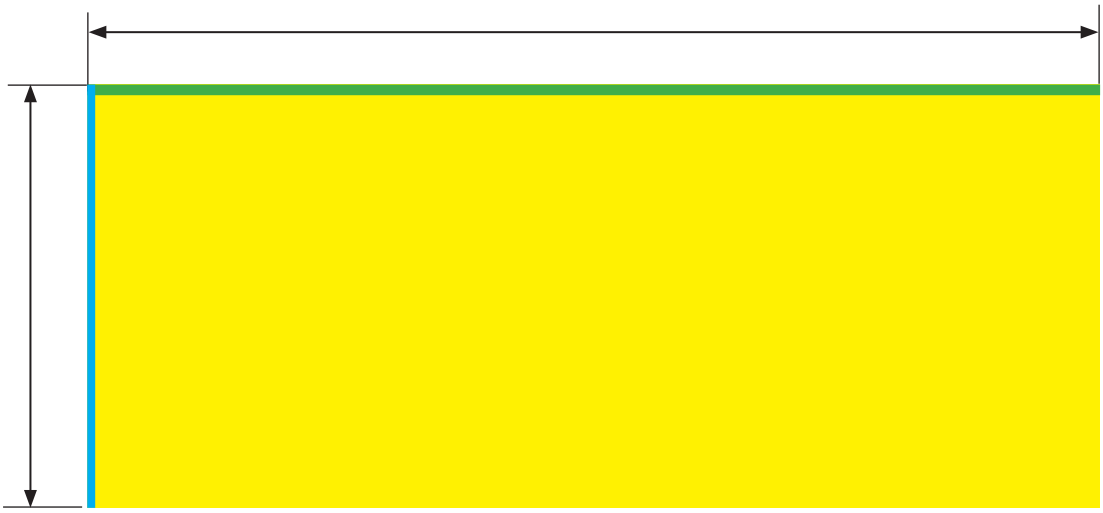

Green Side: _____ Blue Side: _____

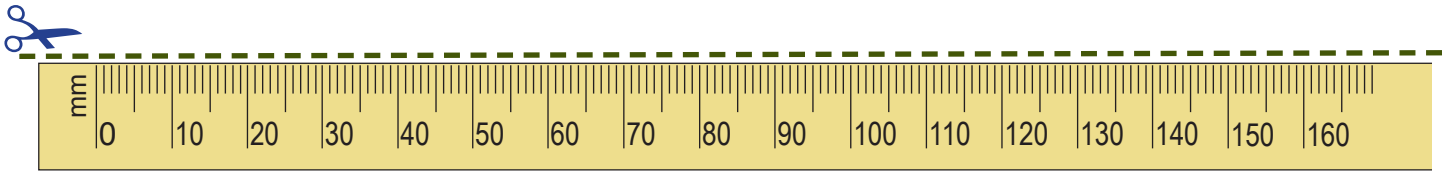

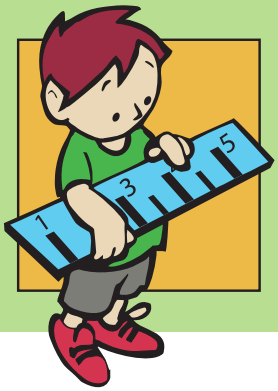

Copyright © 2013 k12mathworksheets.com. All Rights Reserved. Free for educational use at home or in classrooms.

Name: _____

Measuring With a Ruler: Metric Units

There is a ruler below that you may cut out. Use it to measure the following objects. Write your answers in the blanks.

1.

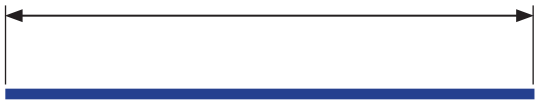

Length: 70mm

2.

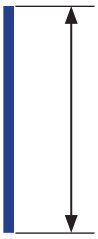

Height: 30mm

3.

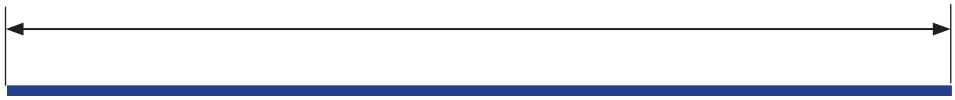

Length: 125mm

4.

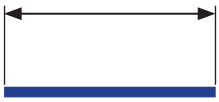

Length: 2.8 cm

5.

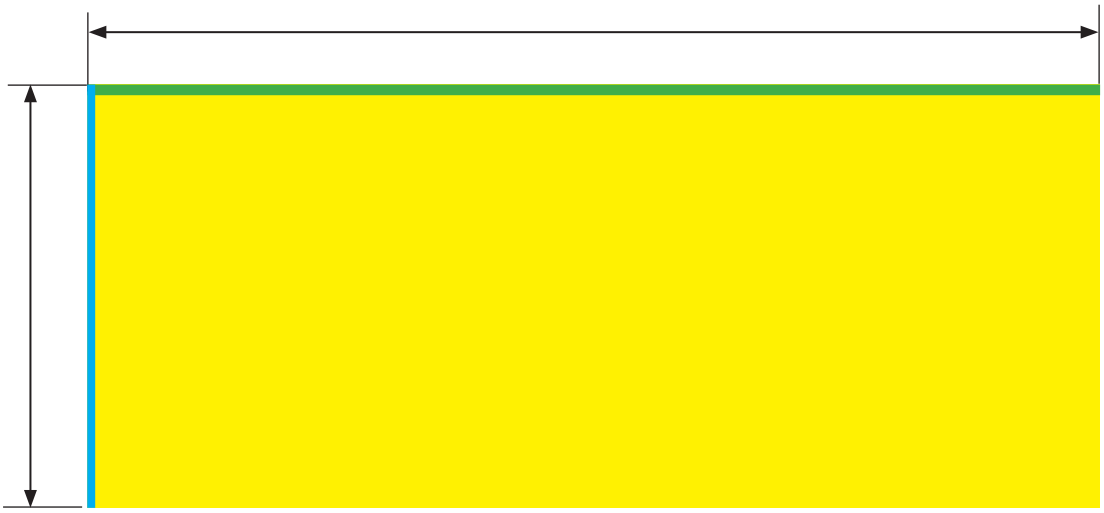

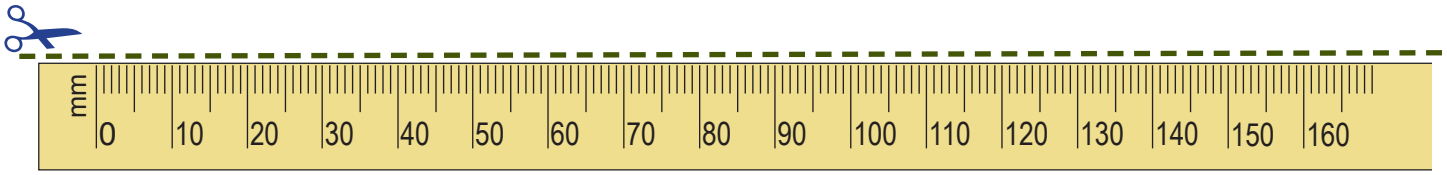

Green Side: 134mm

Blue Side: 56mm

Copyright © 2013 k12mathworksheets.com. All Rights Reserved. Free for educational use at home or in classrooms.