


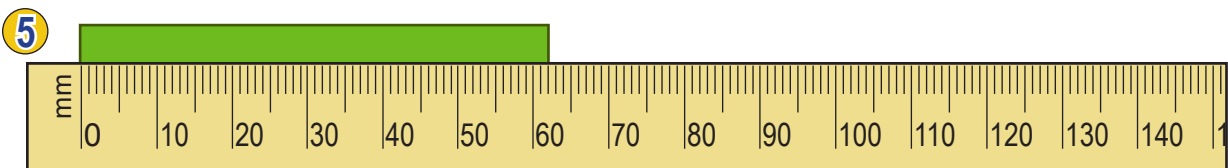






Reading a Ruler: Metric Units

Name: _____

Write the length of the green bar on each ruler below.

Answers




Reading a Ruler: Metric Units


Name: _____

Write the length of the green bar on each ruler below.


Answers




40mm



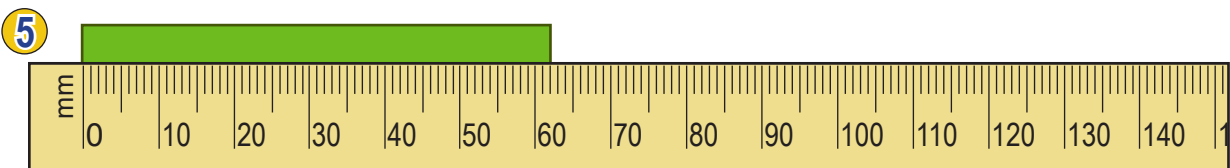
80mm




25mm




115mm




62mm



137mm



74mm



31mm