Dividing Into Groups-Stars

Name: _____

Count the number of stars in each group below. Divide the stars into the correct number of groups. Make sure each group has the same number of stars.

EXAMPLE: Divide into 2 groups

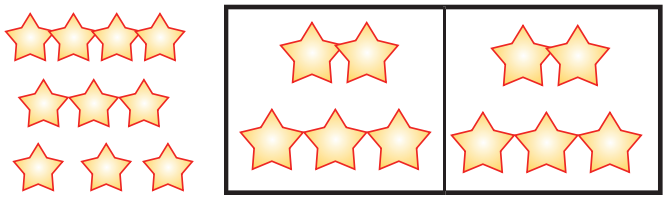

Divide into 2 groups

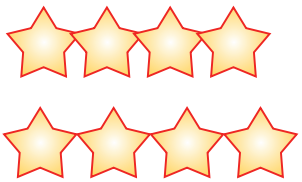

Divide into 2 groups

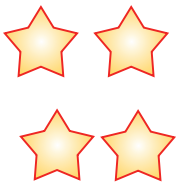

Divide into 2 groups

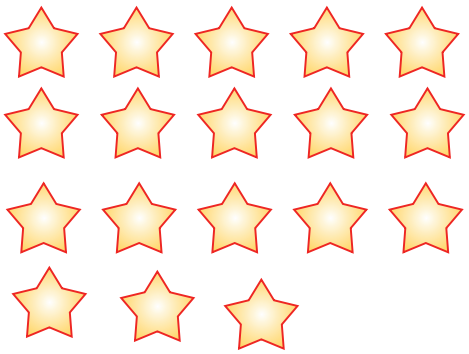

Divide into 4 groups

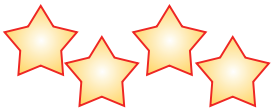

Copyright © 2013 k12mathworksheets.com. All Rights Reserved. Free for educational use at home or in classrooms.

Dividing Into Groups-Stars

Name: _____

Count the number of stars in each group below. Divide the stars into the correct number of groups. Make sure each group has the same number of stars.

EXAMPLE: Divide into 2 groups

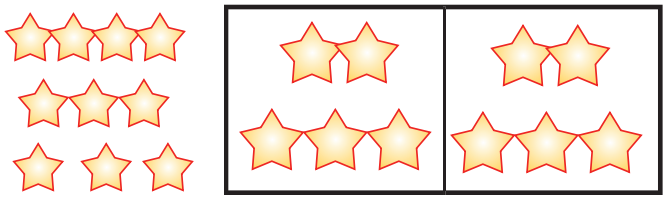

Divide into 2 groups

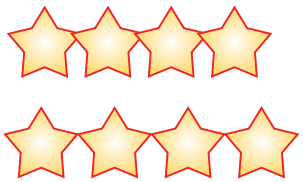

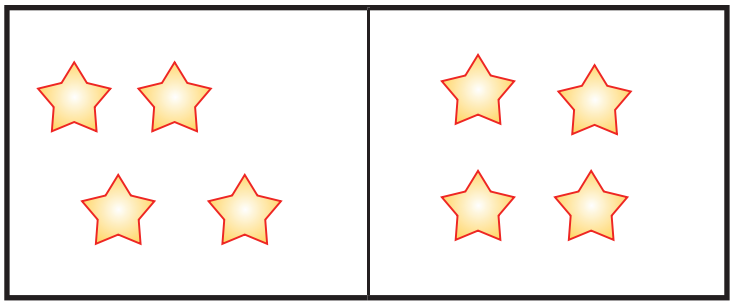

Divide into 2 groups

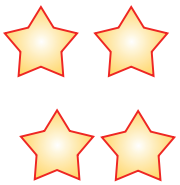

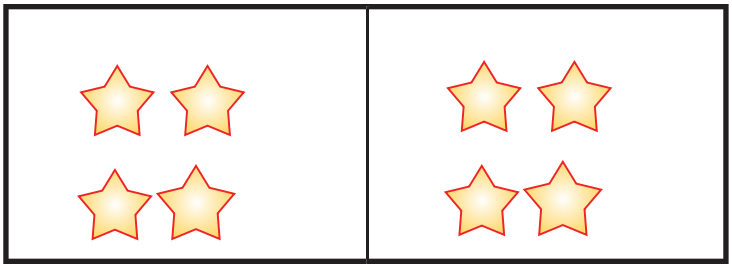

Divide into 2 groups

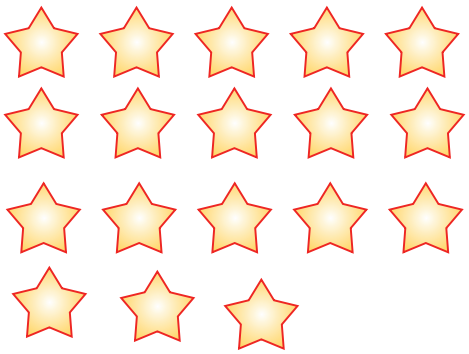

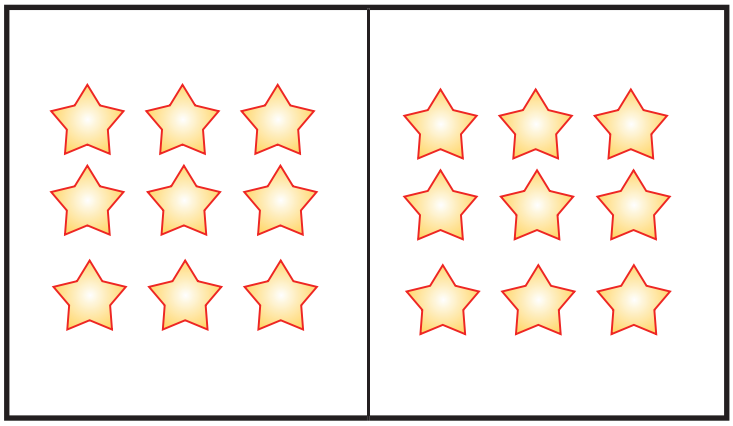

Divide into 4 groups

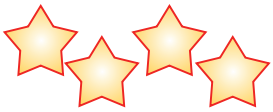

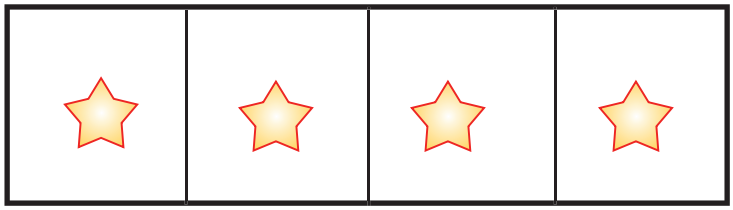

Copyright © 2013 k12mathworksheets.com. All Rights Reserved. Free for educational use at home or in classrooms.