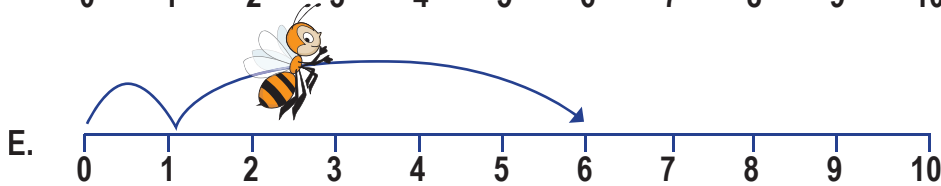

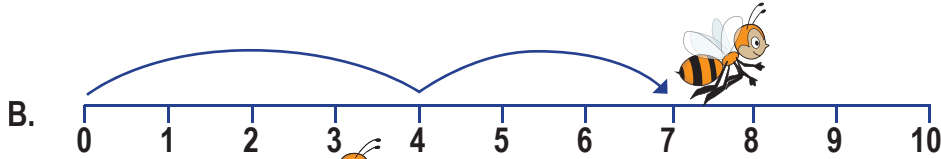


Name: _____

Number Line Addition

Part 1. Write the number sentence for each of the number lines below



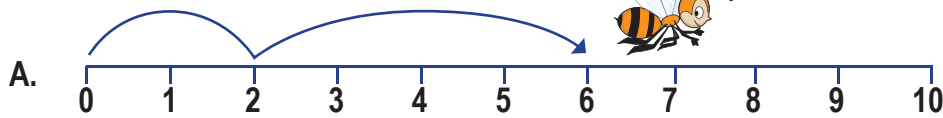
Part II. Draw the number line for each of the following number sentences.



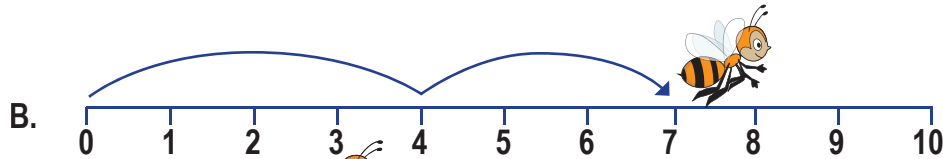
Name: _____

Number Line Addition

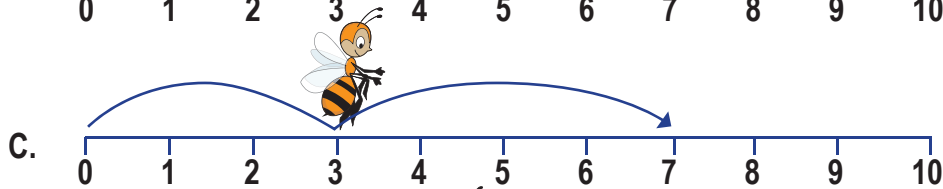
Part 1. Write the number sentence for each of the number lines below




$$2 + 4 = 6$$



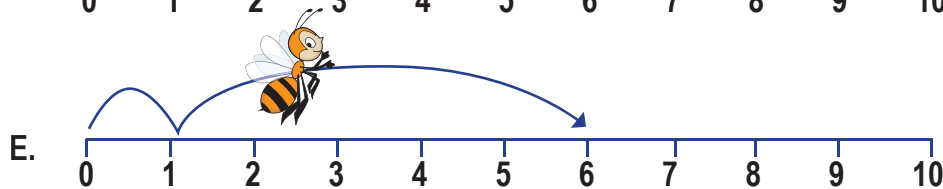
$$4 + 3 = 7$$



$$3 + 4 = 7$$



$$7 + 2 = 9$$



$$1 + 5 = 6$$

Part II. Draw the number line for each of the following number sentences.

