Name:_____

CLOCK WORK

I. Write the correct time as shown on the clock.

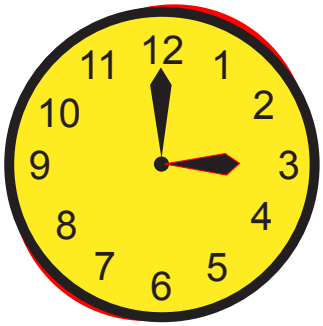

_____

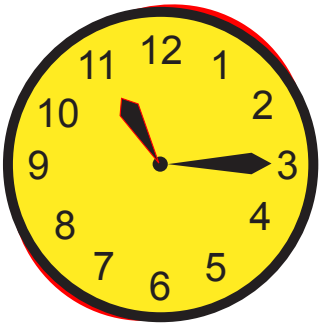

_____

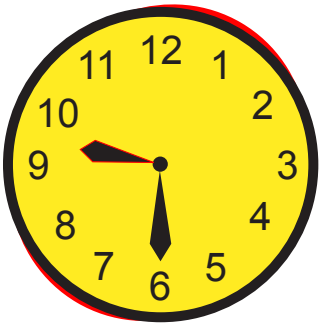

_____

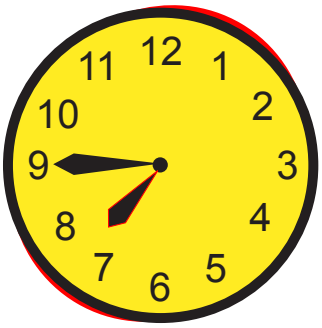

_____

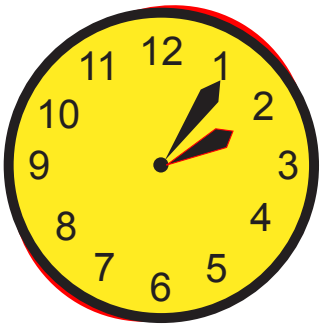

_____

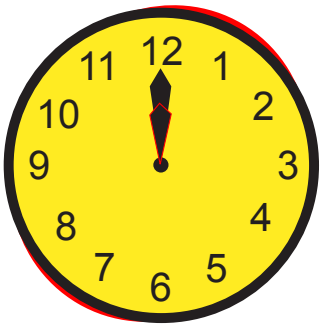

_____

2.

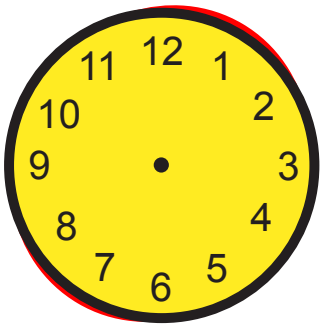

Draw the hands on the clock to show the time.

10:00

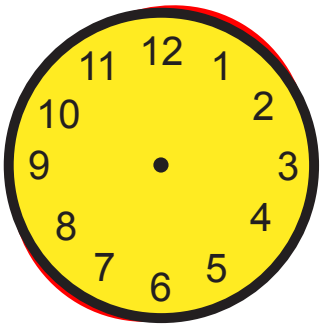

3:40

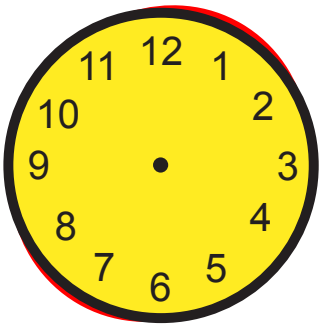

1:20

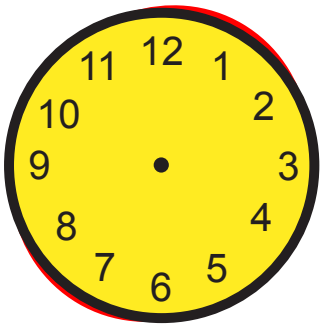

5:50

Copyright © 2012 k12mathworksheets.com. All Rights Reserved. Free for educational use at home or in classrooms.

Name:_____

CLOCK WORK

I.

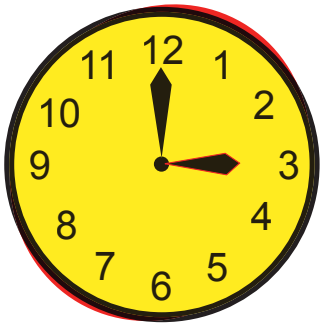

Write the correct time as shown on the clock.

3:00

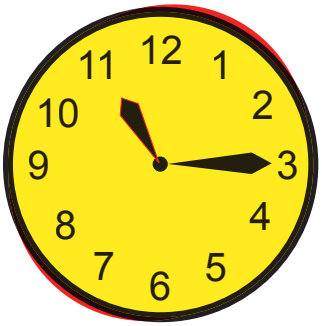

11:15

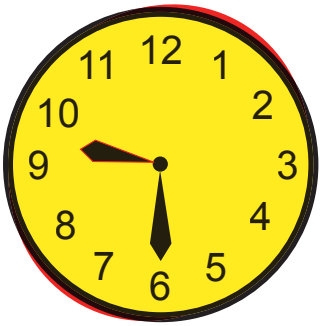

9:30

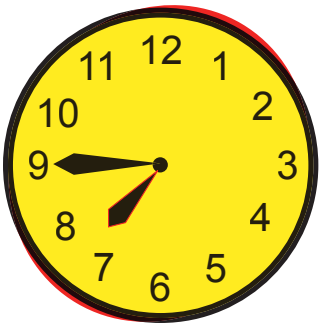

7:45

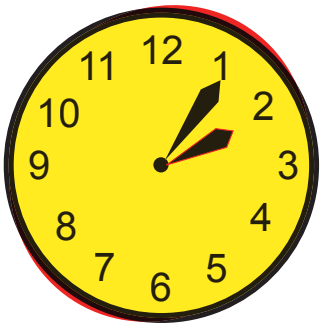

2:05

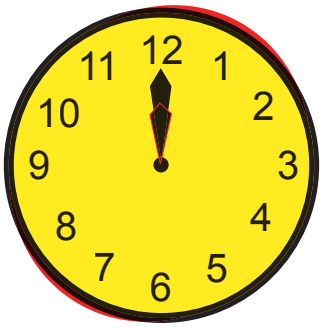

12:00

2.

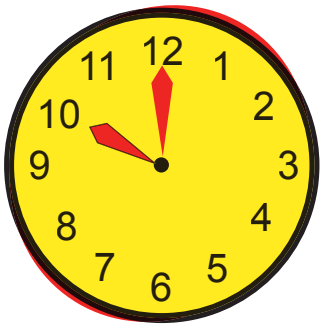

Draw the hands on the clock to show the time.

10:00

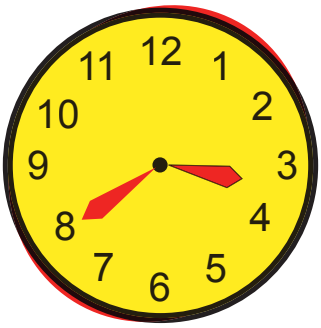

3:40

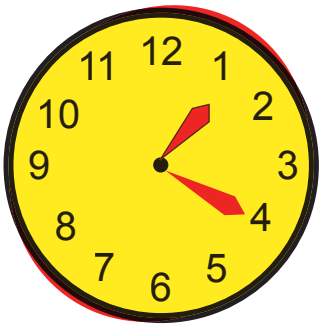

1:20

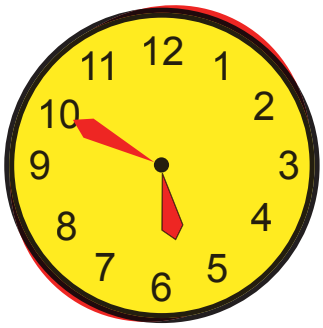

5:50

Copyright © 2012 k12mathworksheets.com. All Rights Reserved. Free for educational use at home or in classrooms.